Adding lengths

1 A short piece of train track is 5 cubes long.

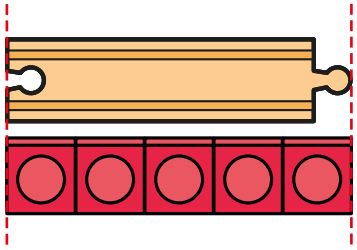

A long piece of train track is 9 cubes long.

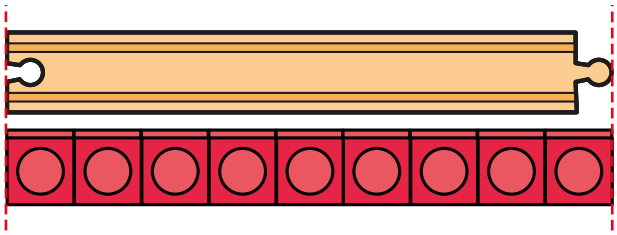

a)

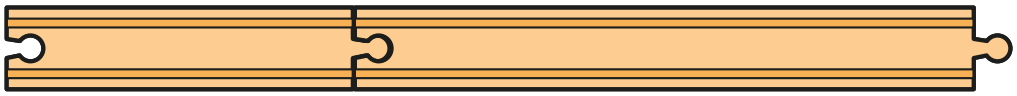

A short and long piece are put together.

What is the total length of the two pieces?

☐ cubes

b)

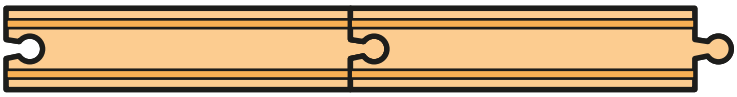

What is the total length of two short pieces?

☐ cubes

2 Mo uses paper clips to measure the length of some objects.

Object	Number of paper clips
scissors 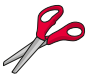	7
book 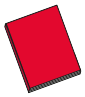	12
pencil 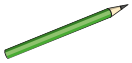	8
rubber 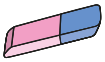	3

a) What is the total length of the scissors and the book?

☐ paper clips

b) What is the total length of the pencil and the rubber?

☐ paper clips

Object	Number of paper clips
scissors 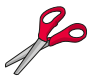	7
book 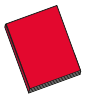	12
pencil 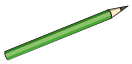	8
rubber 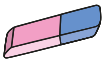	3

c) Which two objects measure 10 paper clips in total?

_____ and _____

d) Which two objects measure 15 paper clips in total?

Is there more than one answer?

© White Rose Maths 2020