Friday 5th February

Section 1

Put the numbers in order, starting with the lowest.

15 18 12 16

Section 2

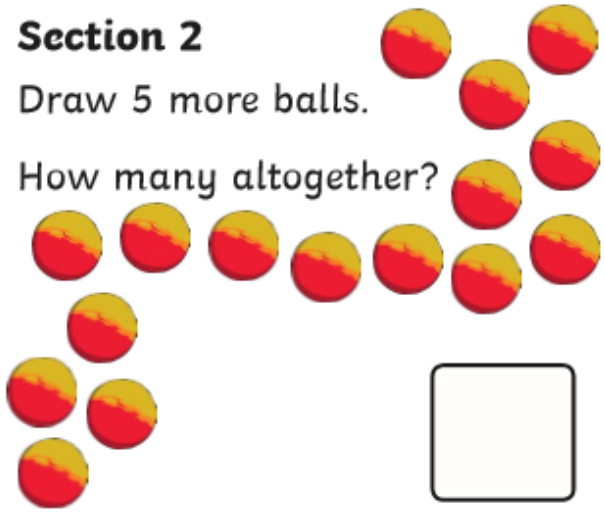

Draw 5 more balls.

How many altogether?

Section 3

11 + 7 =

15 - 7 =

12 - 3 =

Section 4

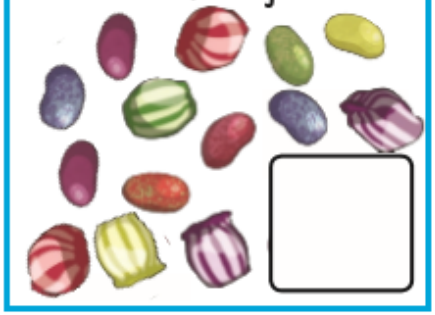

Freija eats half the sweets. How many sweets are left?

Section 5

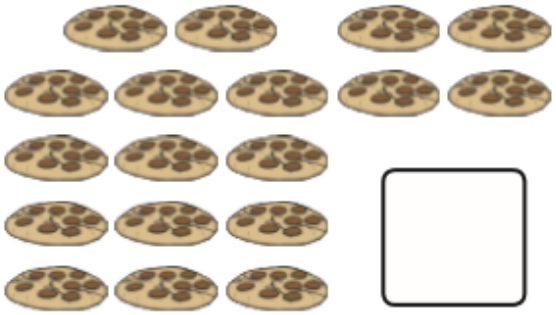

Group the cookies in twos.

How many groups are there?

Section 6

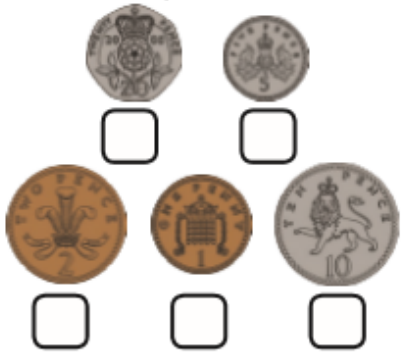

Tick the coins which add to 35p.

Section 7

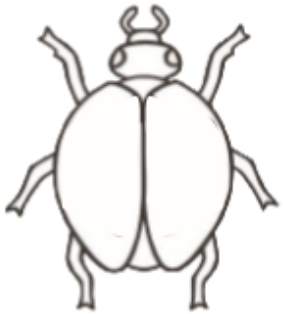

Draw 12 spots onto the ladybird. An equal number on each side.

Section 8

Fill in the missing number.

24, 22, 20, ☐ , 16, 14